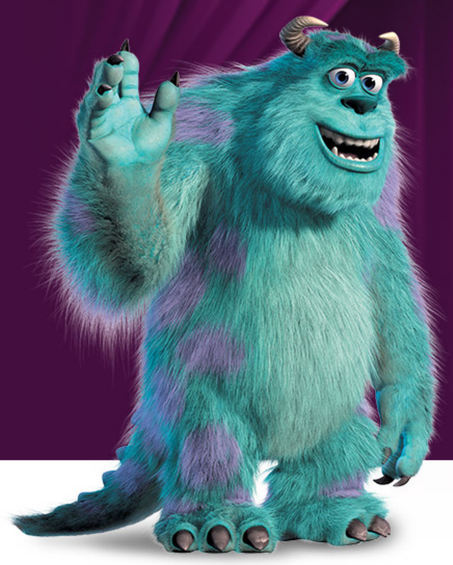

DOMINO STARS
featuring Disney · PIXAR

★ MONSTER MATHS ★

Use your Disney Pixar dominoes to have fun with maths; add, subtract and multiply!

© Disney/Pixar

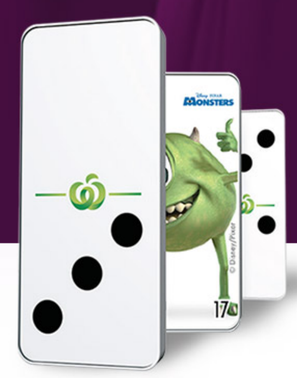

NUMBER OF PLAYERS:
2 to 4

INSTRUCTIONS:

1

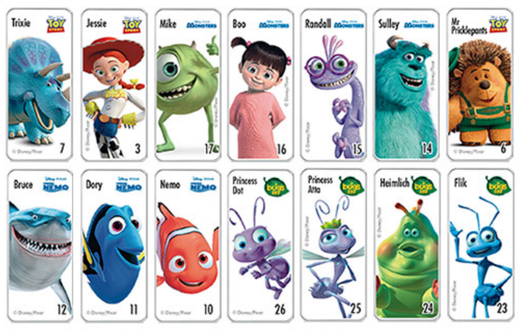

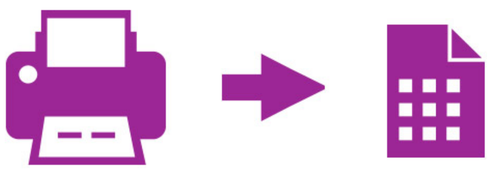

Decide if you want to do addition, subtraction or multiplication. Then print out the matching Monster Maths sheet.

2

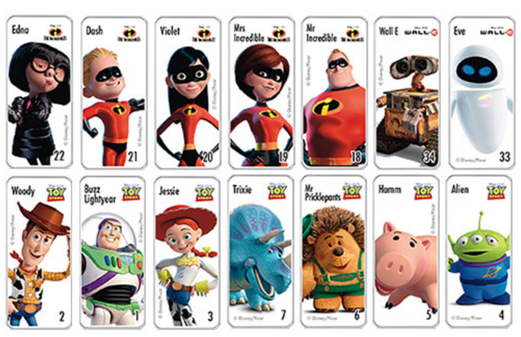

Put all your Disney Pixar dominoes together and shuffle them with the dots facing down

3

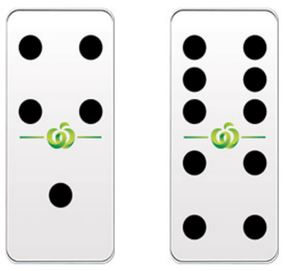

Now pick up any two dominoes and draw the dots onto your Monster Maths sheets as per step 4.

4

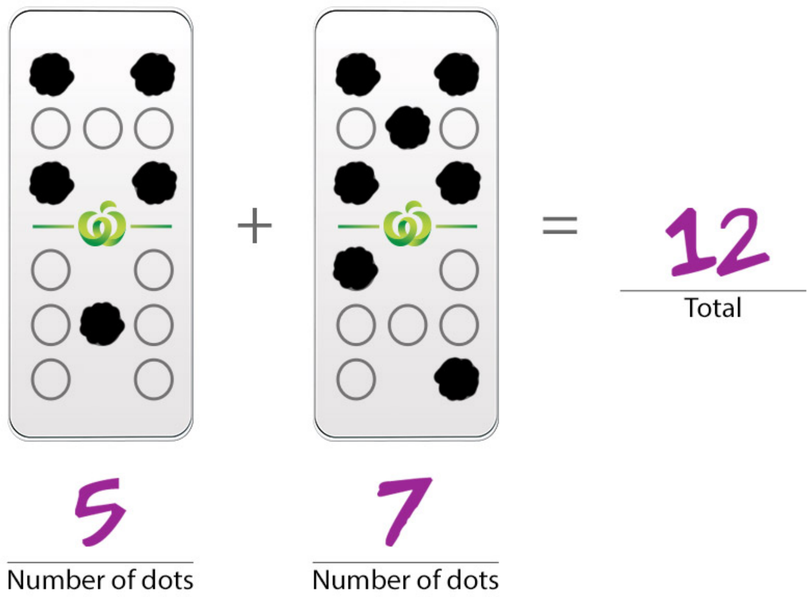

Add up the number of dots on each side and write the number below each domino.

5 Then simply do the sums and work out your answers.

6

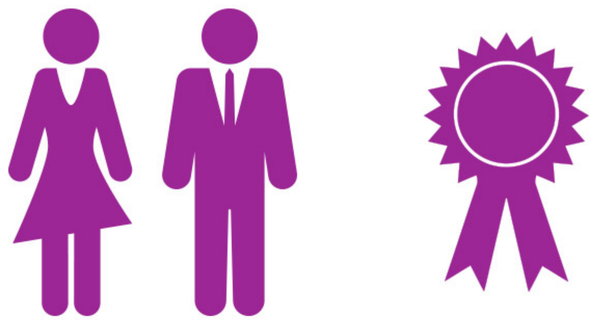

When you're done, get your family or a friend to check the answers for you.

Name: _____ **Date:** _____

the fresh food people
Woolworths

DOMINO STARS

featuring Disney · PIXAR

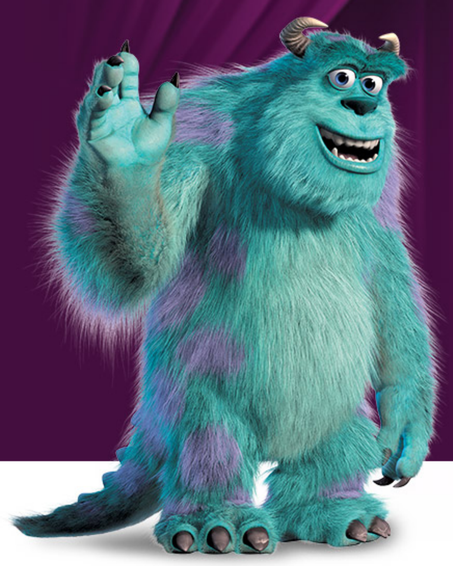

★ MONSTER MATHS ★

Use your Disney Pixar dominoes to have fun with maths; add, subtract and multiply!

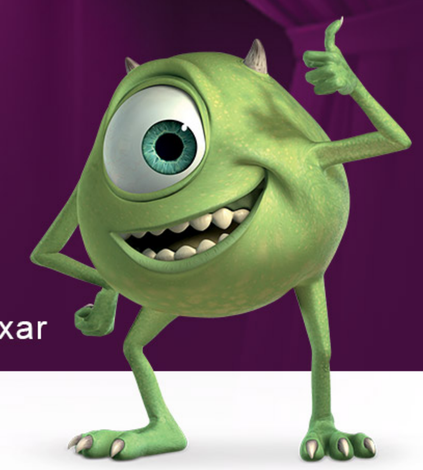

© Disney/Pixar

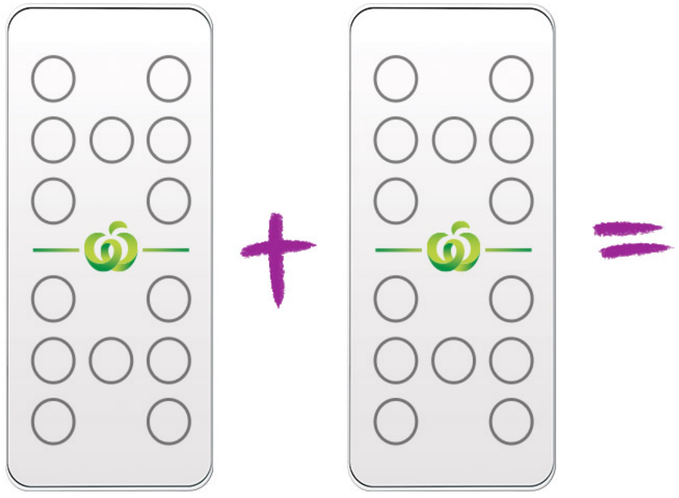

Number of dots _____ Number of dots _____ Total _____

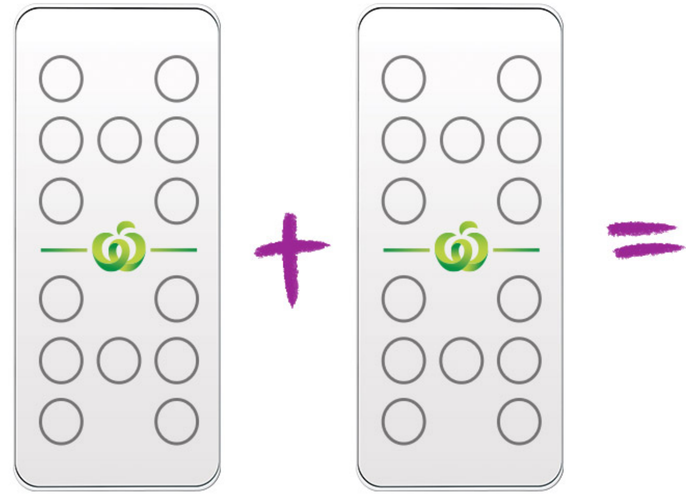

Number of dots _____ Number of dots _____ Total _____

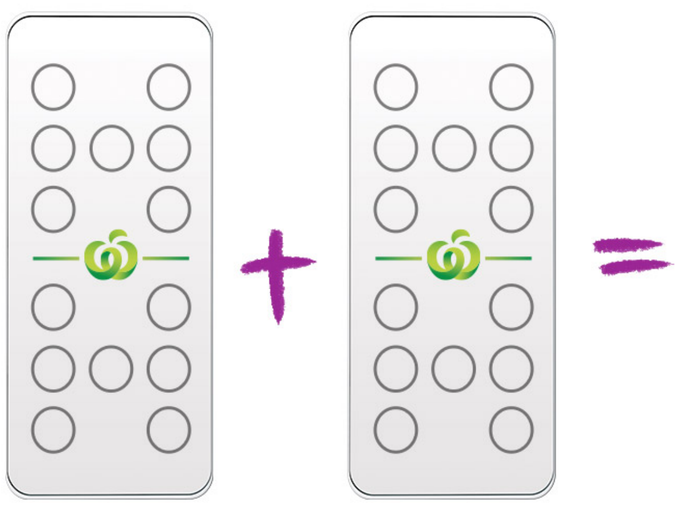

Number of dots _____ Number of dots _____ Total _____

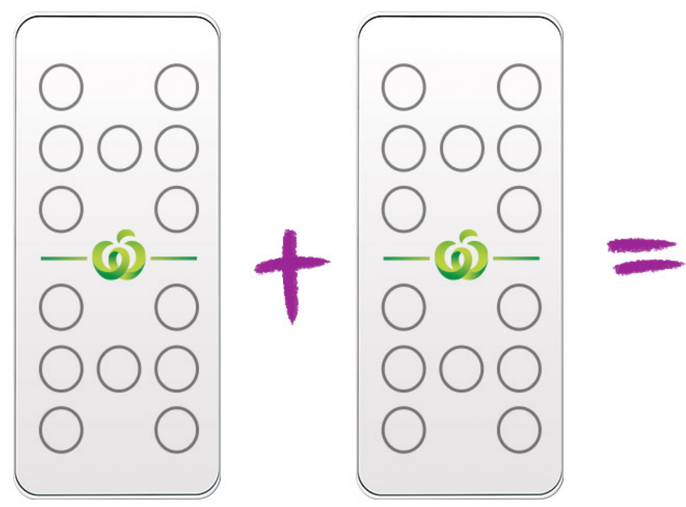

Number of dots _____ Number of dots _____ Total _____

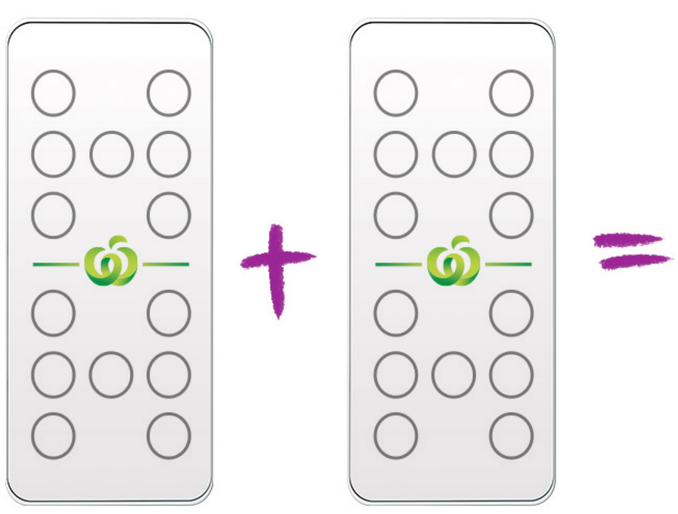

Number of dots _____ Number of dots _____ Total _____

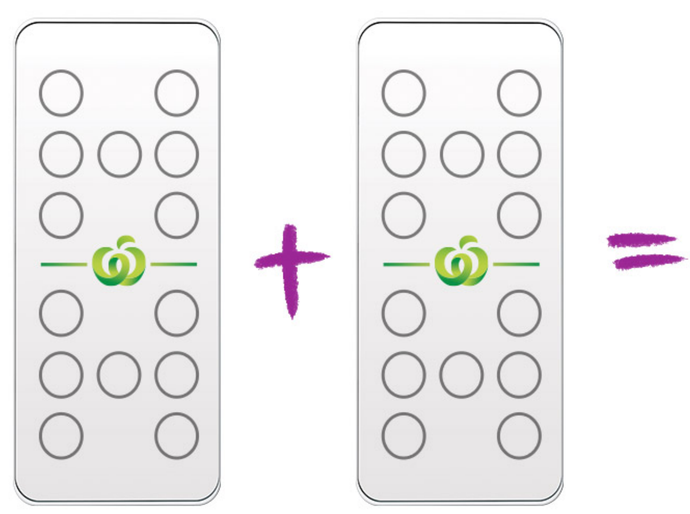

Number of dots _____ Number of dots _____ Total _____

Name: _____ **Date:** _____

the fresh food people Woolworths

DOMINO STARS

featuring Disney · PIXAR

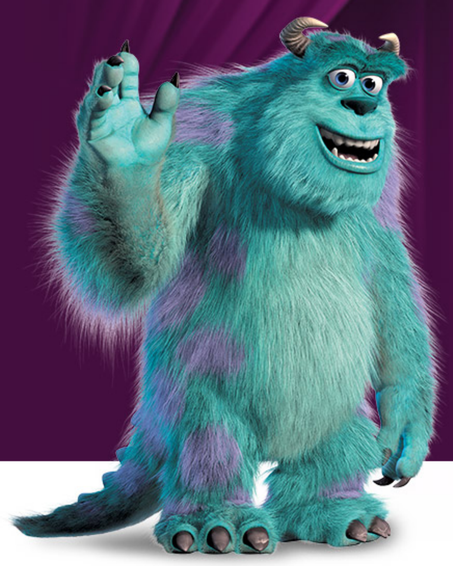

★ MONSTER MATHS ★

Use your Disney Pixar dominoes to have fun with maths; add, subtract and multiply!

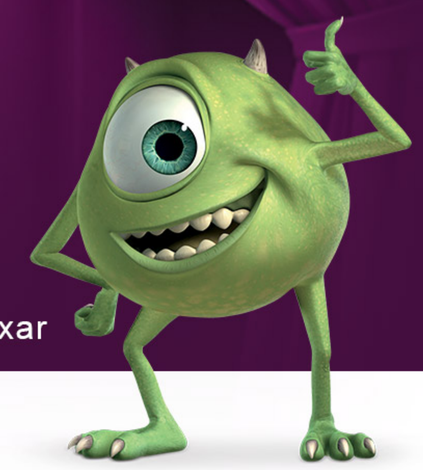

© Disney/Pixar

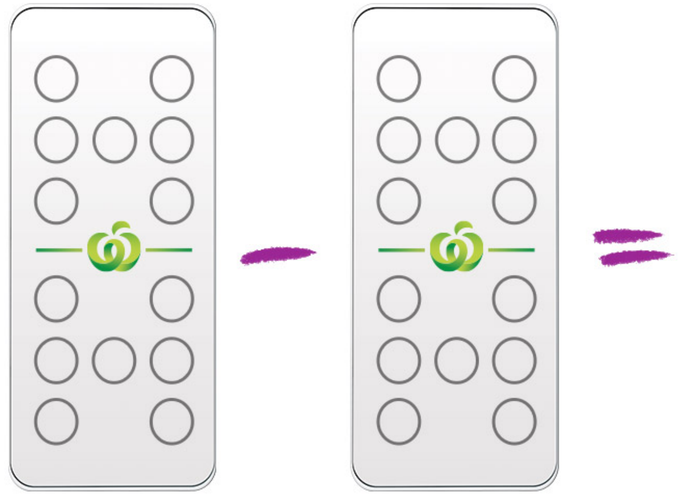

Number of dots _____ Number of dots _____ Total _____

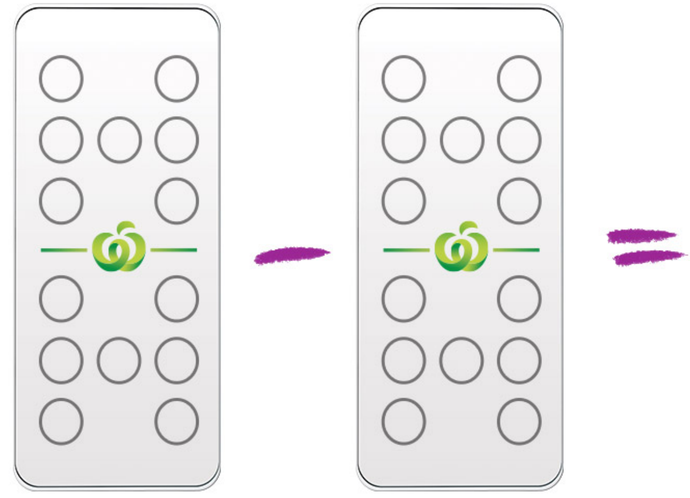

Number of dots _____ Number of dots _____ Total _____

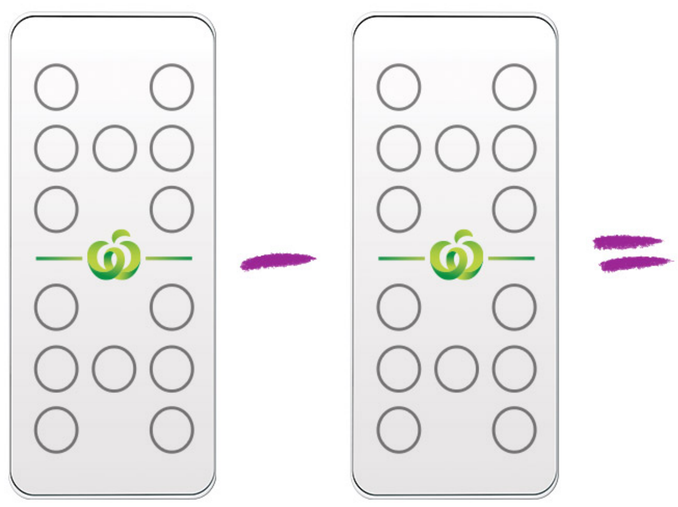

Number of dots _____ Number of dots _____ Total _____

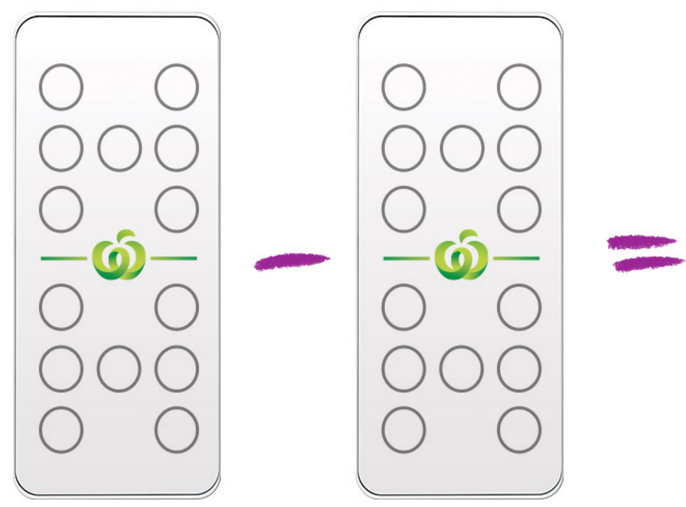

Number of dots _____ Number of dots _____ Total _____

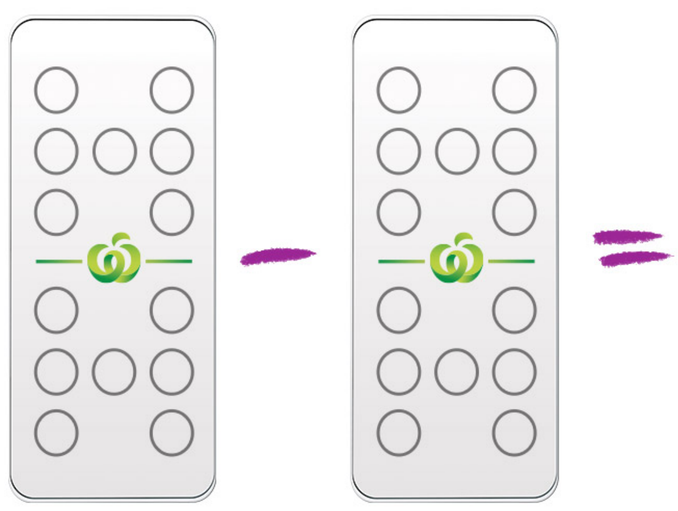

Number of dots _____ Number of dots _____ Total _____

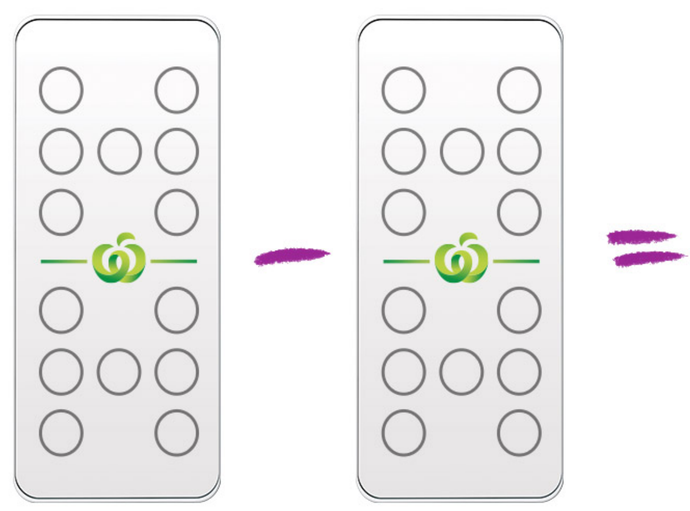

Number of dots _____ Number of dots _____ Total _____

Name: _____ **Date:** _____

the fresh food people Woolworths

DOMINO STARS

featuring Disney · PIXAR

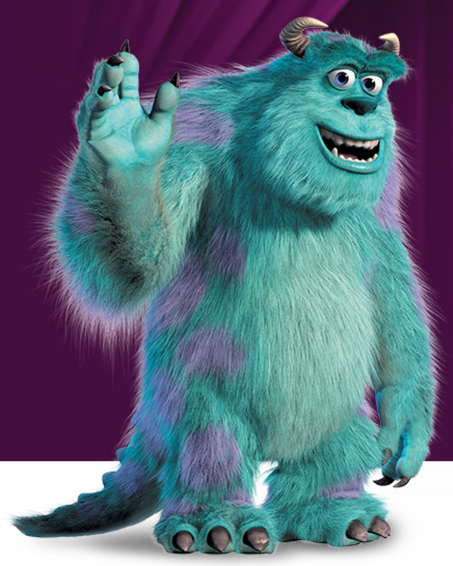

★ MONSTER MATHS ★

Use your Disney Pixar dominoes to have fun with maths; add, subtract and multiply!

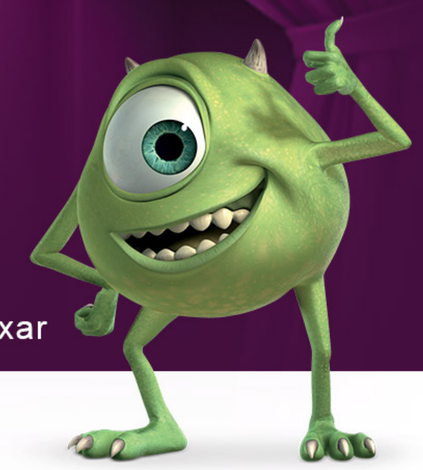

© Disney/Pixar

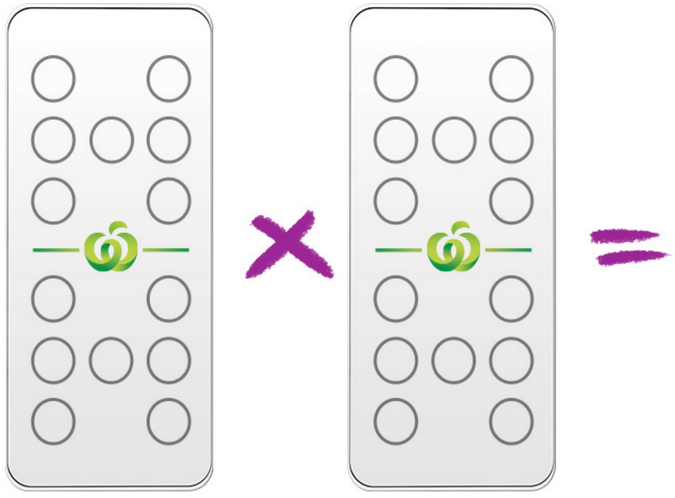

Number of dots _____ × Number of dots _____ = _____ Total

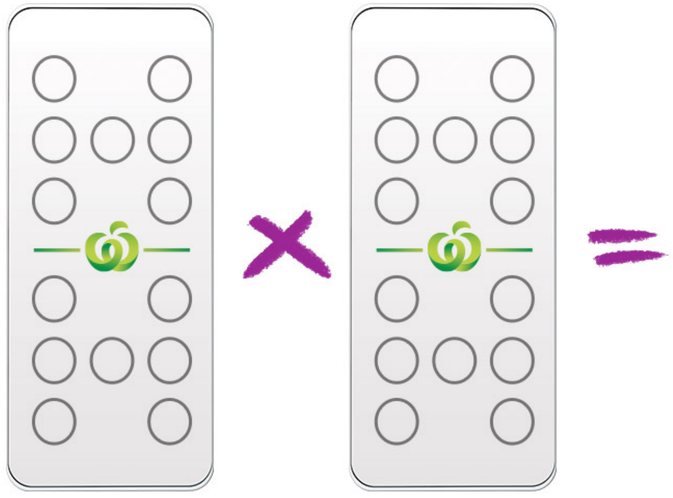

Number of dots _____ × Number of dots _____ = _____ Total

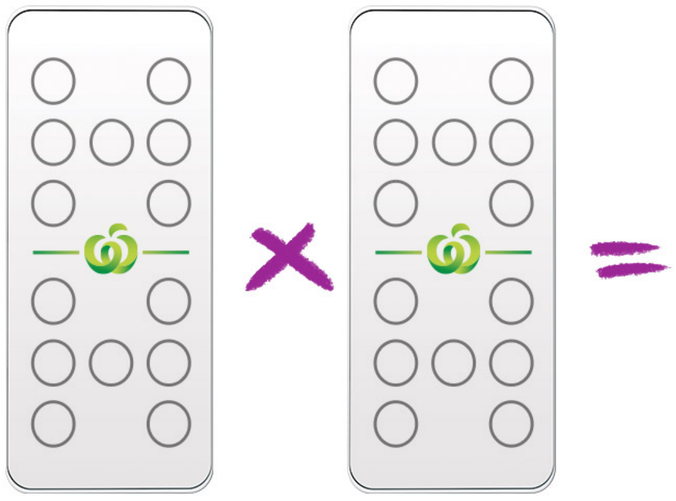

Number of dots _____ × Number of dots _____ = _____ Total

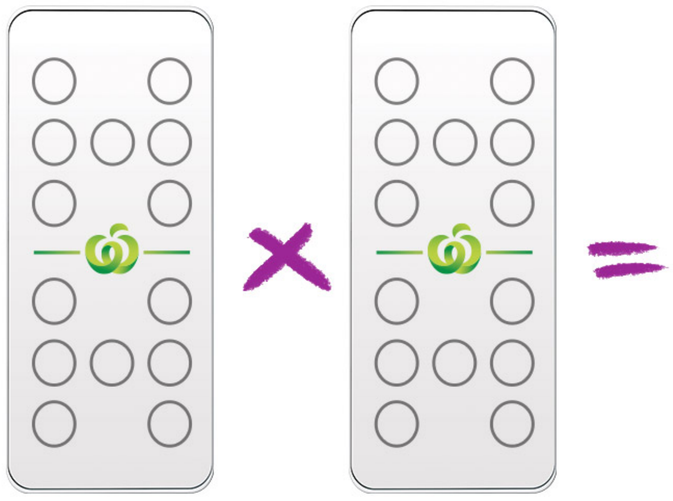

Number of dots _____ × Number of dots _____ = _____ Total

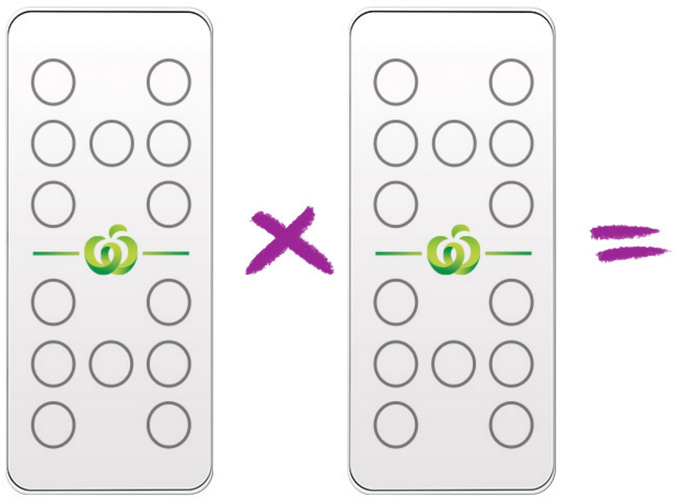

Number of dots _____ × Number of dots _____ = _____ Total

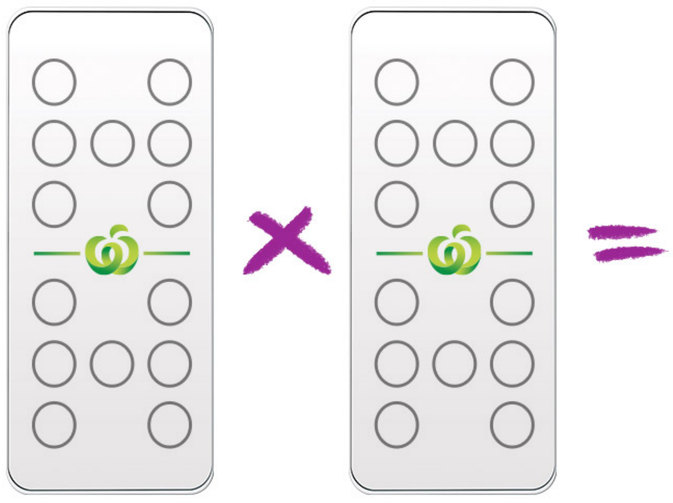

Number of dots _____ × Number of dots _____ = _____ Total

Name: _____ **Date:** _____

the fresh food people Woolworths